Telling the Time

Write down the time each clock is showing on the line underneath.

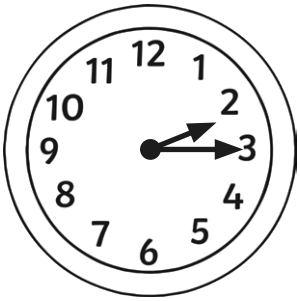

_____

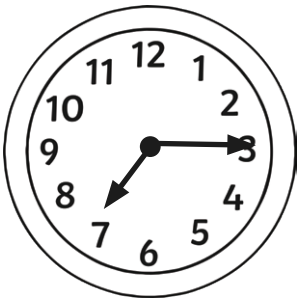

_____

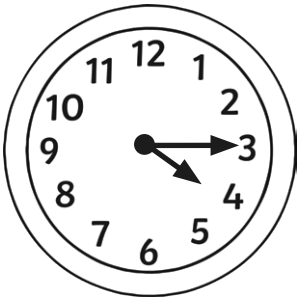

_____

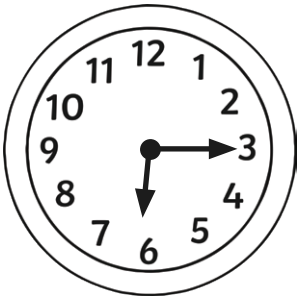

_____

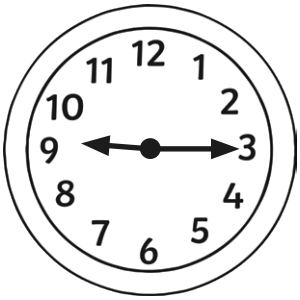

_____

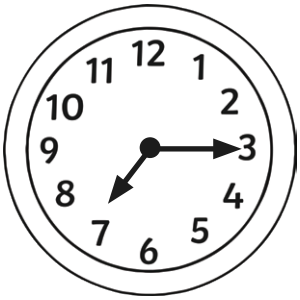

_____

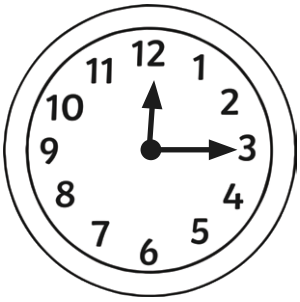

_____

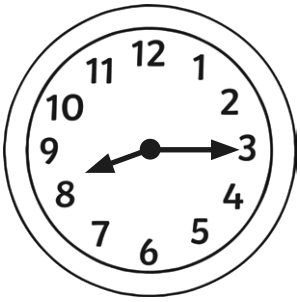

_____

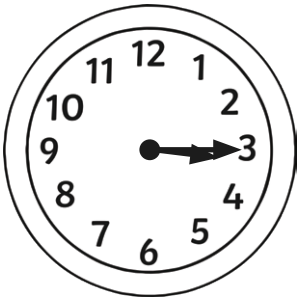

_____

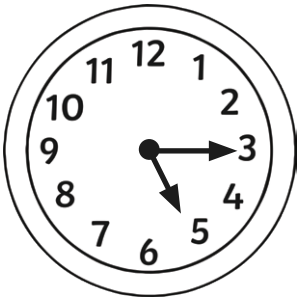

_____

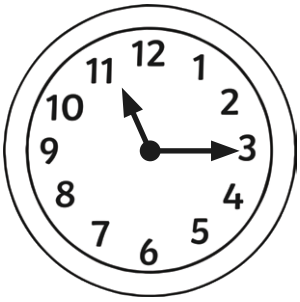

_____

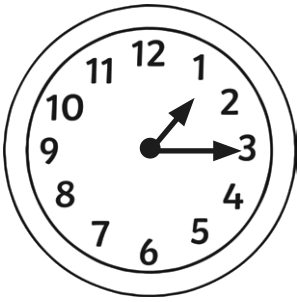

_____

visit twinkl.com

Telling the Time

Write down the time each clock is showing on the line underneath.

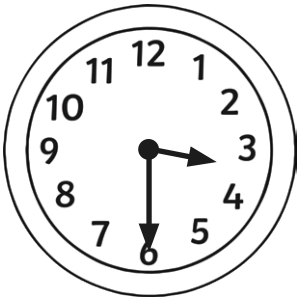

_____

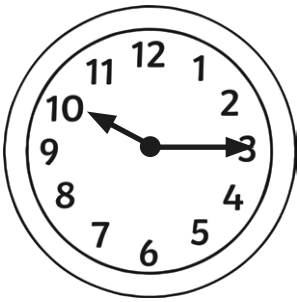

_____

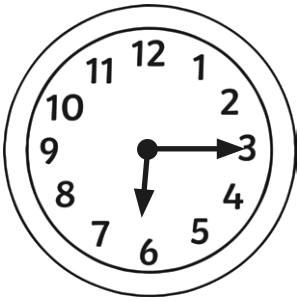

_____

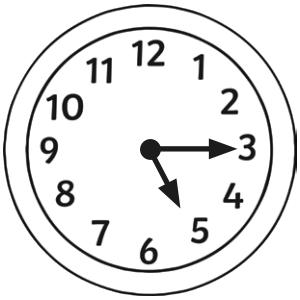

_____

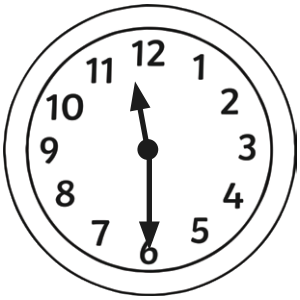

_____

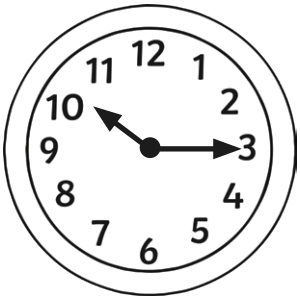

_____

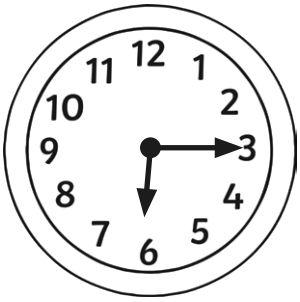

_____

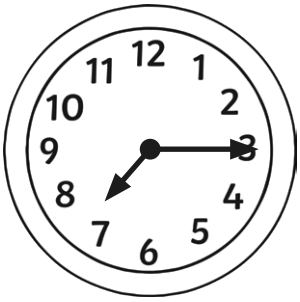

_____

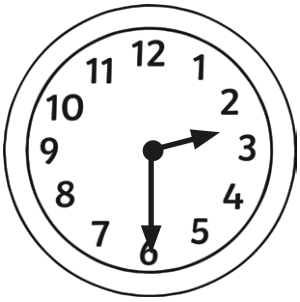

_____

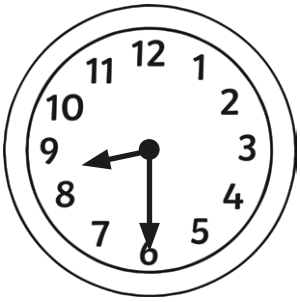

_____

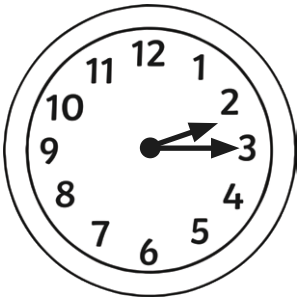

_____

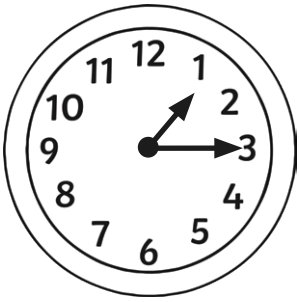

_____

visit twinkl.com

Telling the Time

Write down the time each clock is showing on the line underneath.

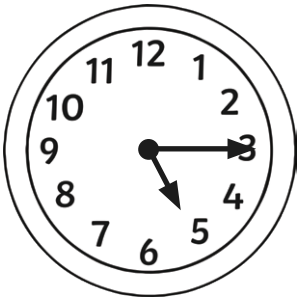

_____

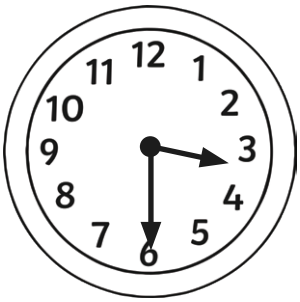

_____

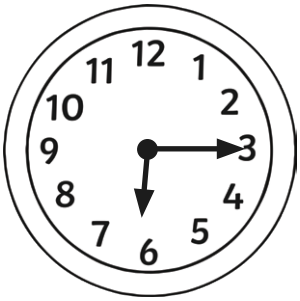

_____

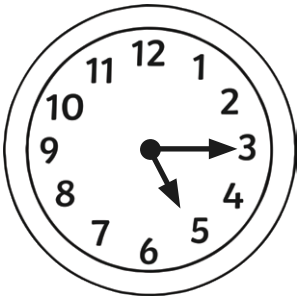

_____

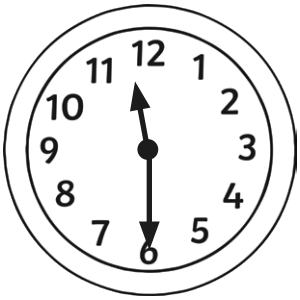

_____

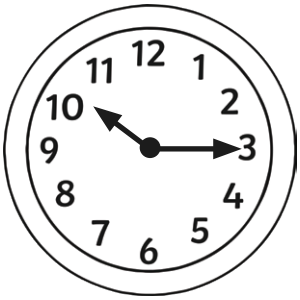

_____

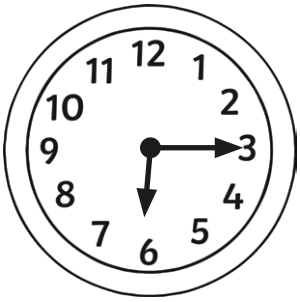

_____

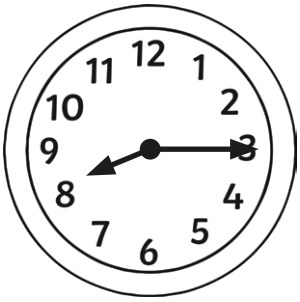

_____

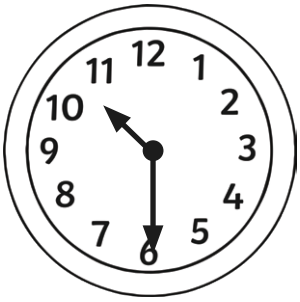

_____

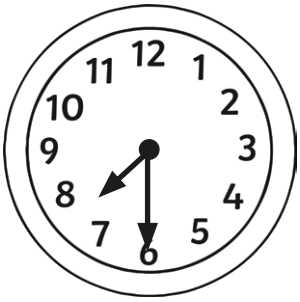

_____

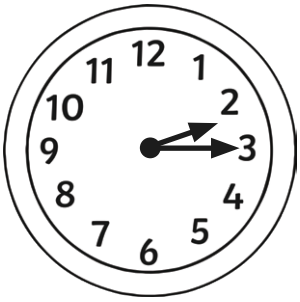

_____

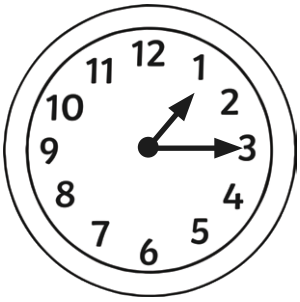

_____

visit twinkl.com

Telling the Time **Answers**

Write down the time each clock is showing on the line underneath.

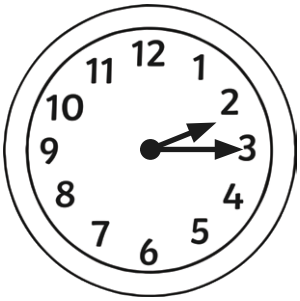 Quarter past 2	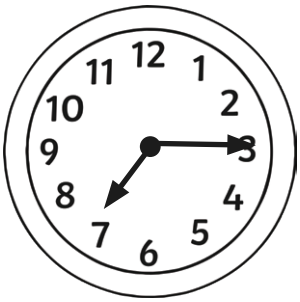 Quarter past 7	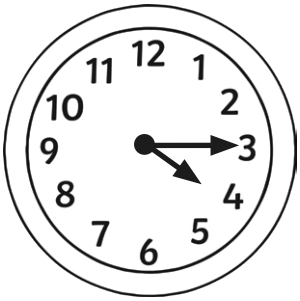 Quarter past 4
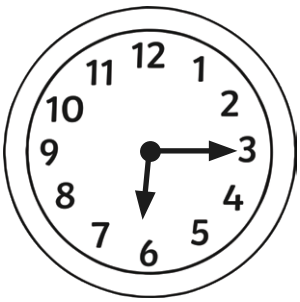 Quarter past 6	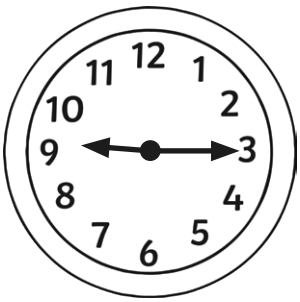 Quarter past 9	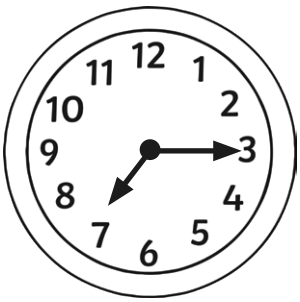 Quarter past 7
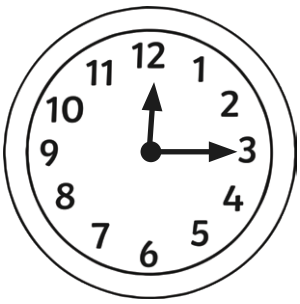 Quarter past 12	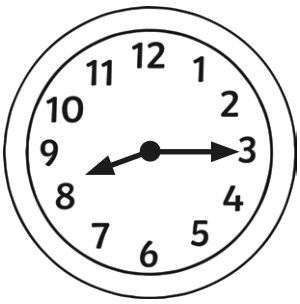 Quarter past 8	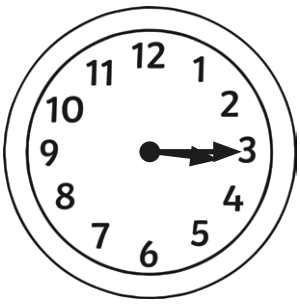 Quarter past 3
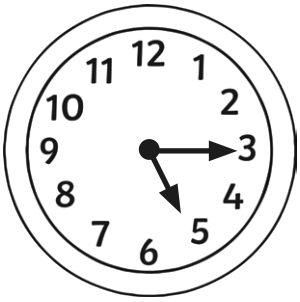 Quarter past 5	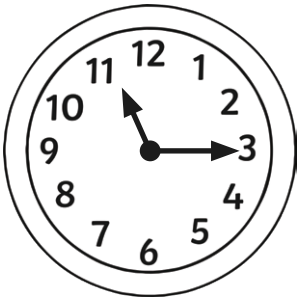 Quarter past 11	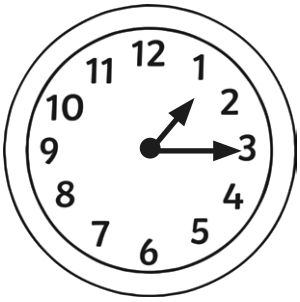 Quarter past 1

visit twinkl.com

Telling the Time **Answers**

Write down the time each clock is showing on the line underneath.

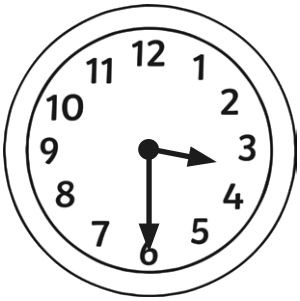 Half past 3	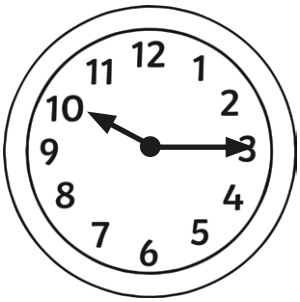 Quarter past 10	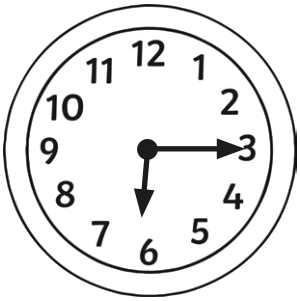 Quarter past 6
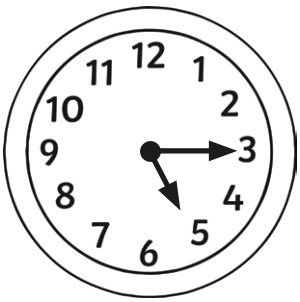 Quarter past 5	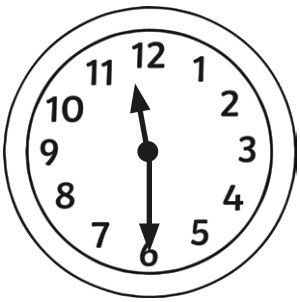 Half past 11	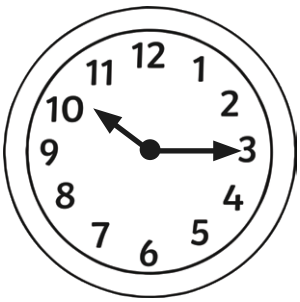 Quarter past 10
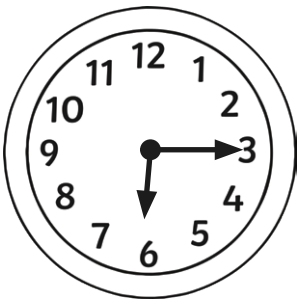 Quarter past 6	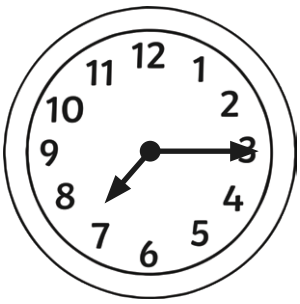 Quarter past 7	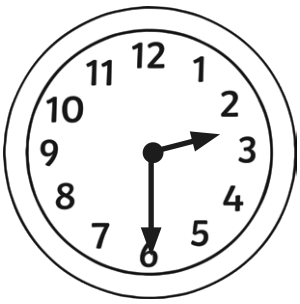 Half past 2
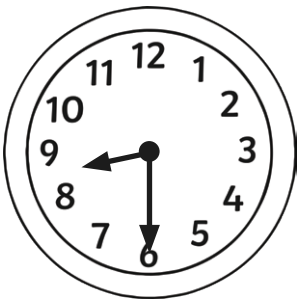 Half past 8	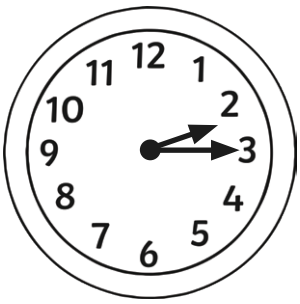 Quarter past 2	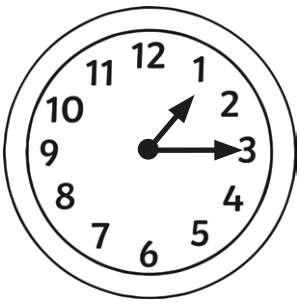 Quarter past 1

visit twinkl.com

Telling the Time **Answers**

Write down the time each clock is showing on the line underneath.

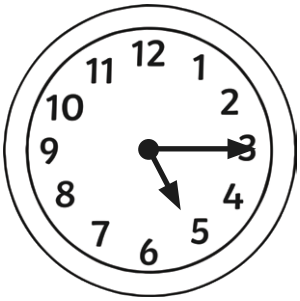 Quarter past 5	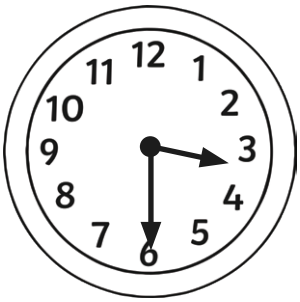 Half past 3	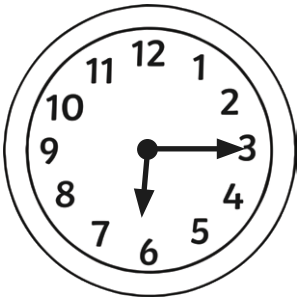 Quarter past 6
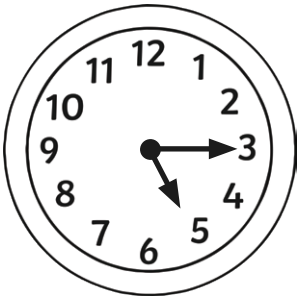 Quarter past 5	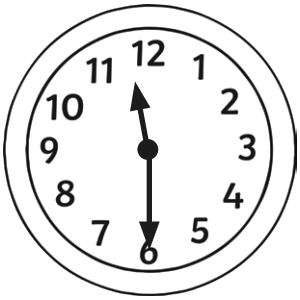 Half past 11	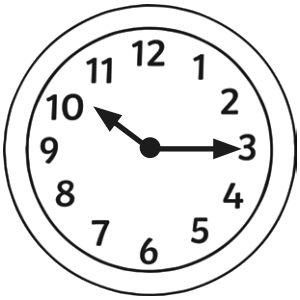 Quarter past 10
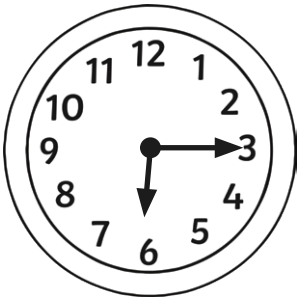 Quarter past 6	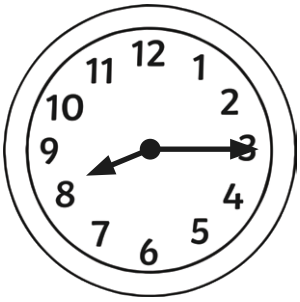 Quarter past 8	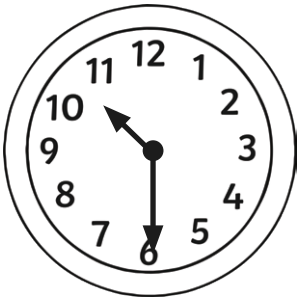 Half past 10
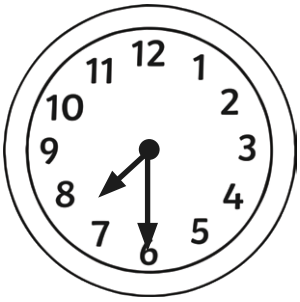 Half past 7	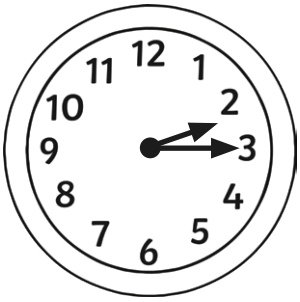 Quarter past 2	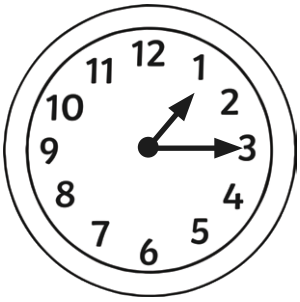 Quarter past 1

visit twinkl.com